10より　おおきい　かず　2

2

がつ　　にち

なまえ	

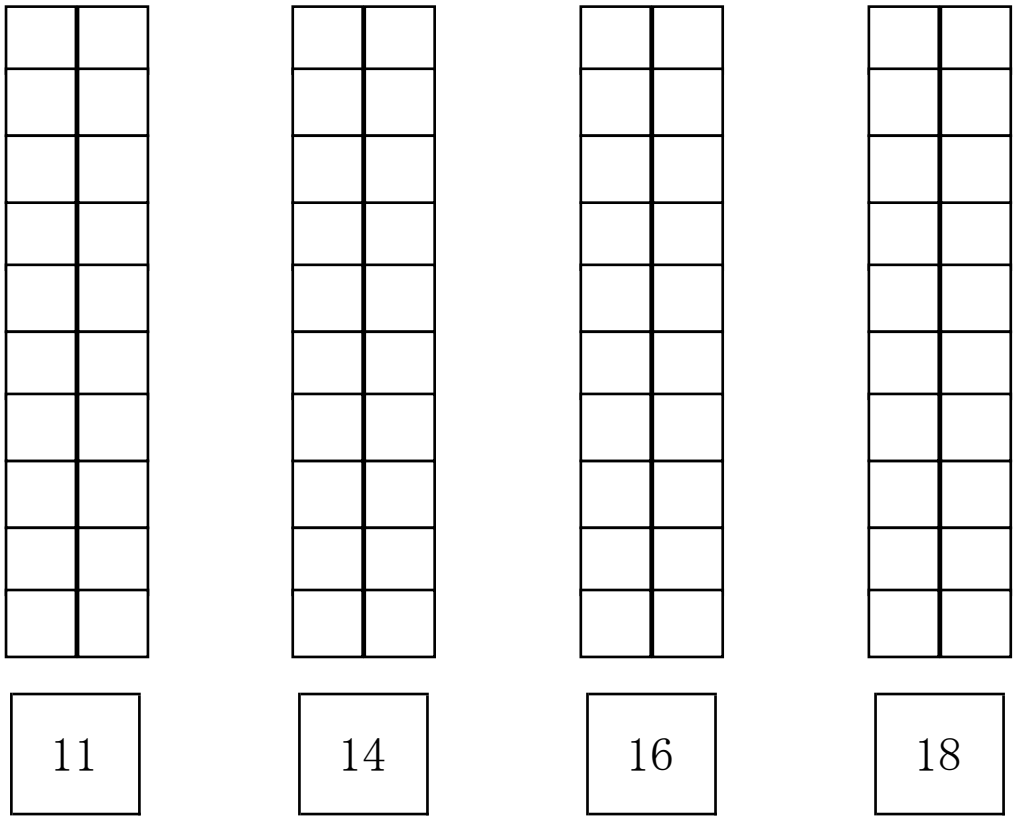

1 すうじの　かずと　おなじ　かずに　なるように

□に　いろを　ぬりましょう。

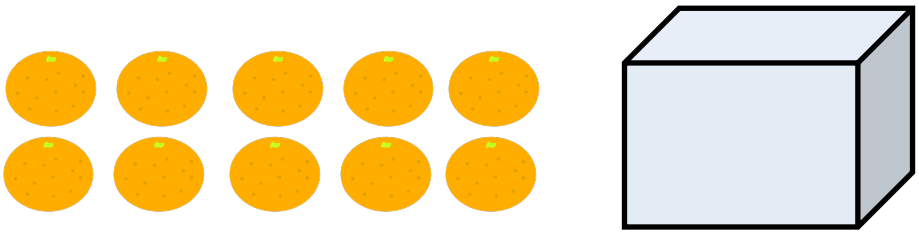

2 みかんが　ぜんぶで　16 こ　あります。
はこの　なかに　なんこ　はいって　いますか。

□ こ

こたえ

1

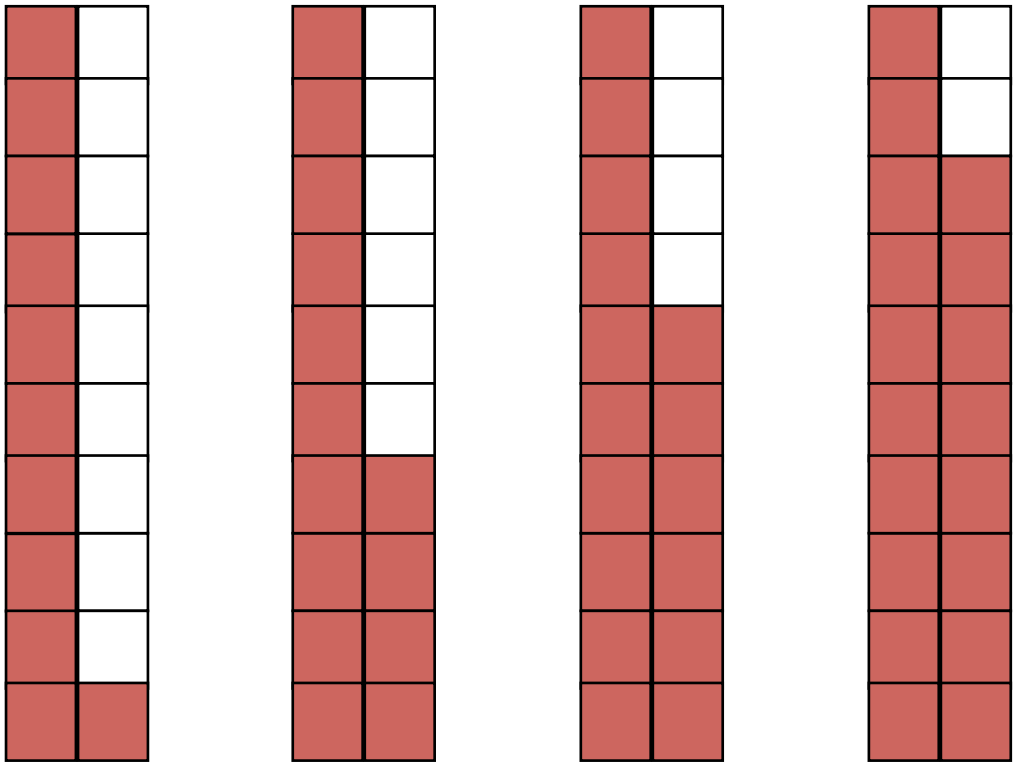

11　14　16　18

2

6　こ