# 10より　おおきい　かず　2

1

がつ　　にち　　なまえ

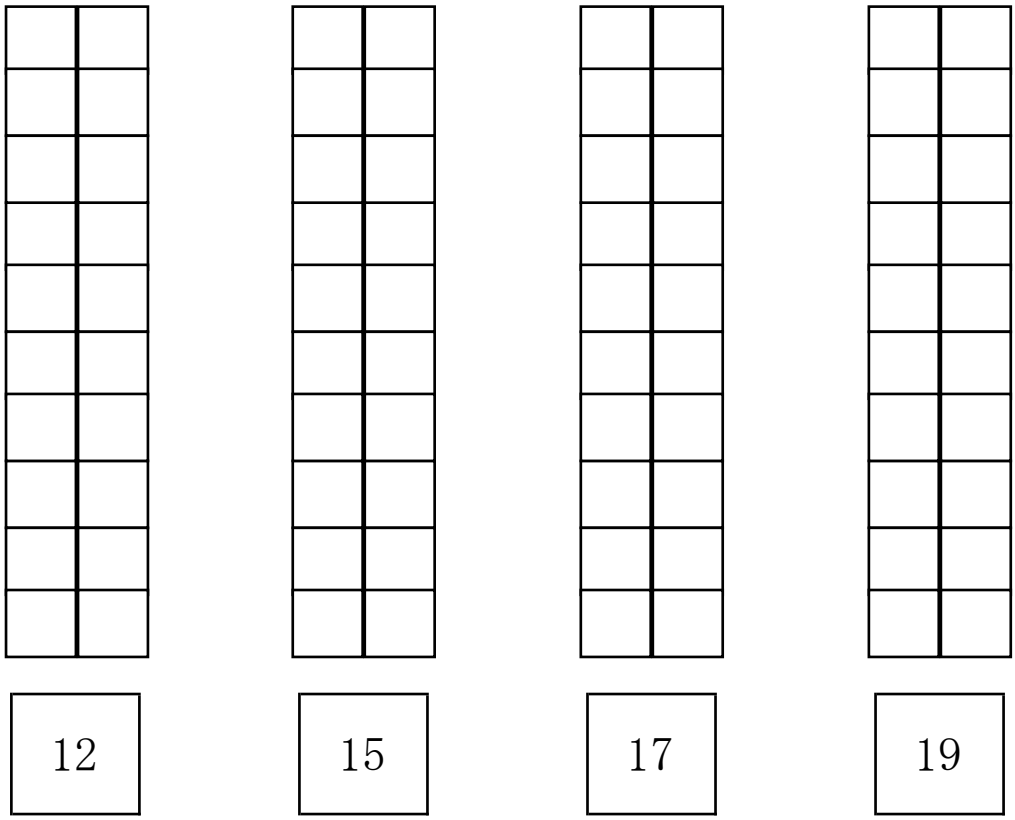

1 すうじの　かずと　おなじ　かずに　なるように
□に　いろを　ぬりましょう。

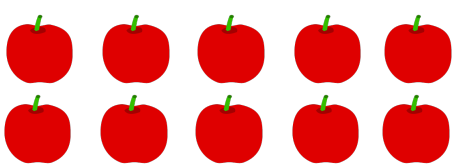

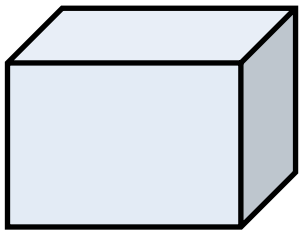

2 りんごが　ぜんぶで　14 こ　あります。
はこの　なかに　なんこ　はいって　いますか。

□ こ

こたえ

1

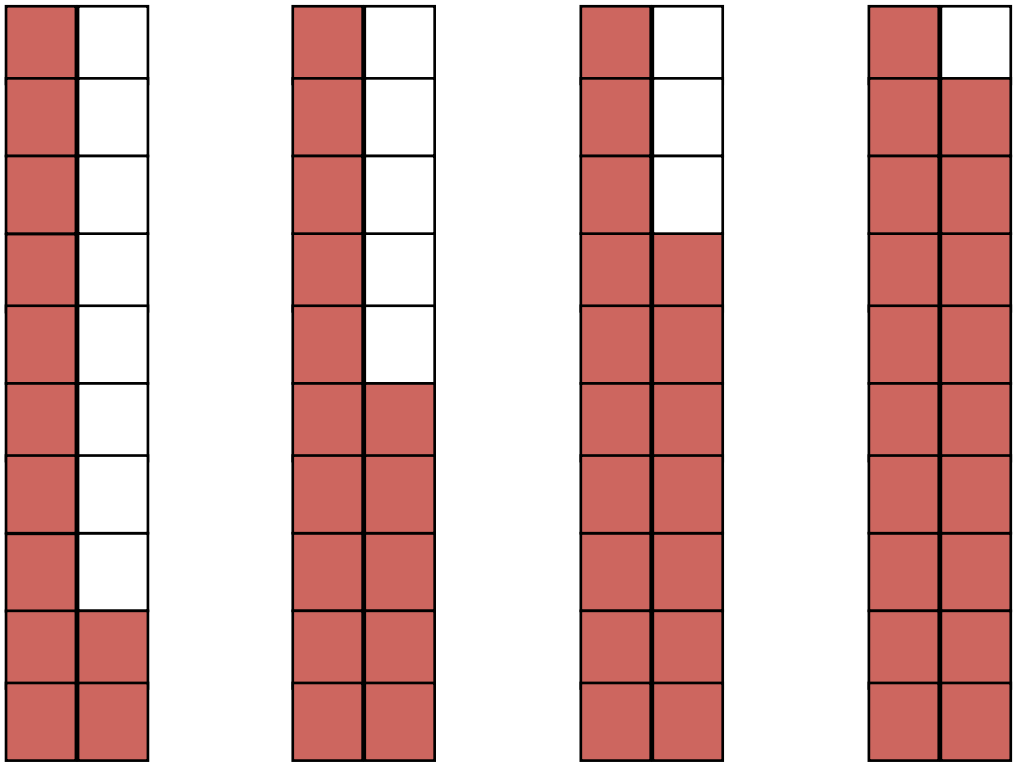

12　15　17　19

2

4　こ